Name:_____ Class:_____ Date:_____

GrK Q2 Benchmark Student Copy

1.

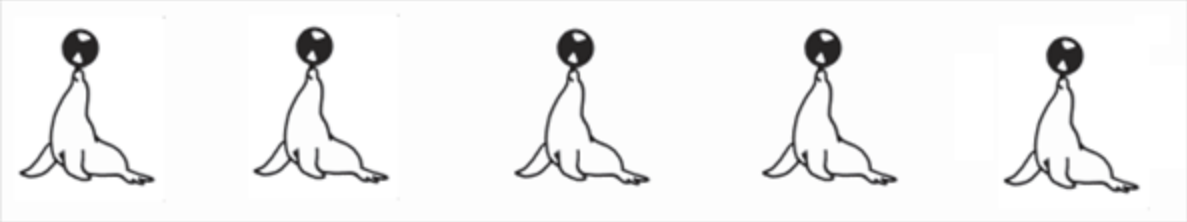

Draw a box around the first seal. Draw an X on the second seal. Draw a circle around the fifth seal. K.CC.4a

Indicate the answer choice that best completes the statement or answers the question.

2. Choose the object that holds more.

a.

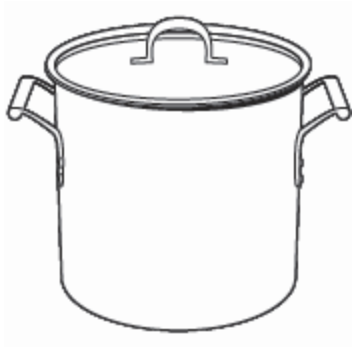

b.

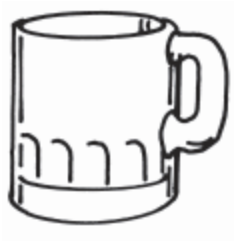

Name:_____ Class:_____ Date:_____

GrK Q2 Benchmark Student Copy

3. Choose the object that is lighter.

a.

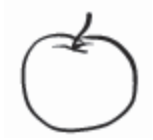

b.

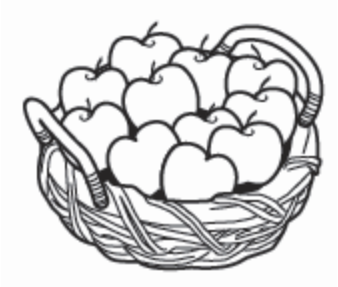

Identify the pattern. Draw the shapes to copy the pattern. Draw a circle around the shape that could come next.

4.

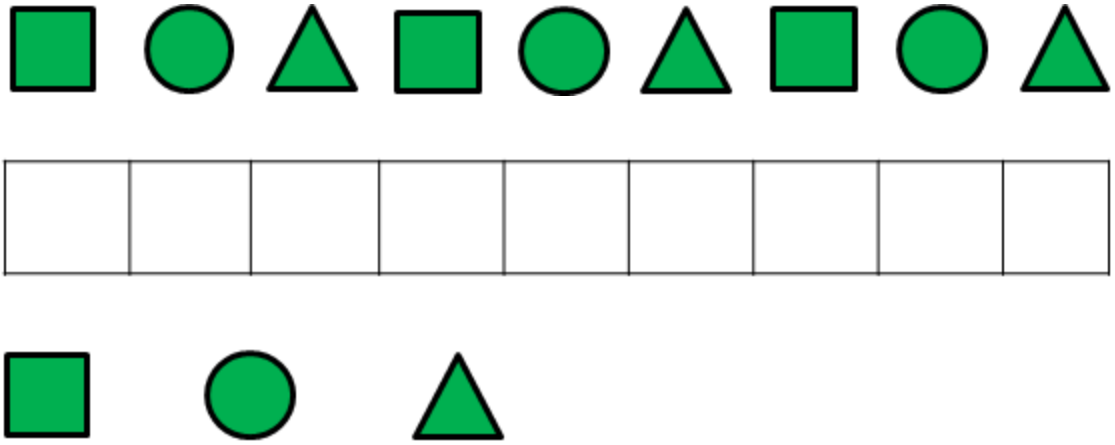

Name:_____ Class:_____ Date:_____

GrK Q2 Benchmark Student Copy

Indicate the answer choice that best completes the statement or answers the question.

5. Select the person who is shorter.

a.

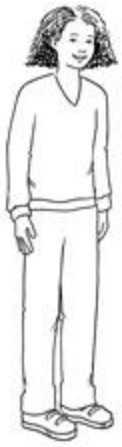

b.

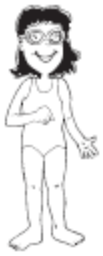

6.

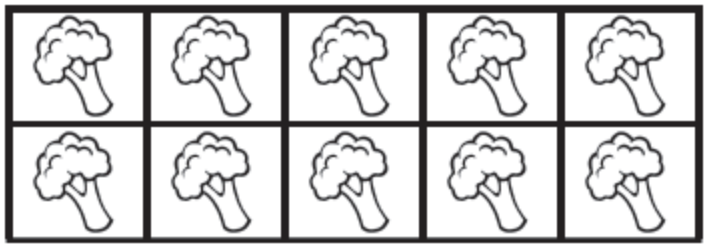

Count the objects. Write the number.

_____

_ _ _

_____