Name:_____ Class:_____ Date:_____

GR1 Q2 Benchmark Teacher Copy

Select the correct answer.

__ 1.

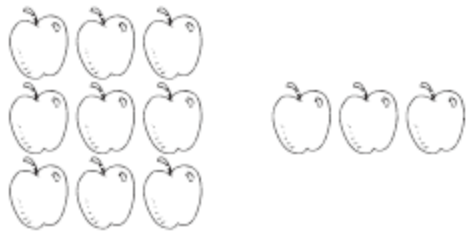

Count on to add. 1.OA.5

9 + 3 = _____

a. 9 b. 10
c. 11 d. 12

__ 2. Find the greater number. Count on to add. 1.OA.6

6 + 2 = _____

a. 5 b. 6
c. 7 d. 8

Write the correct answer.

3.

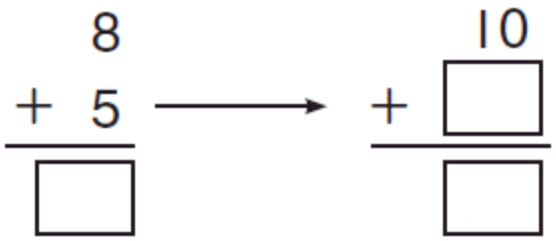

Make a ten to add. Write the sum. 1.OA.6

_____

_____

Name:_____ Class:_____ Date:_____

GR1 Q2 Benchmark Teacher Copy

4.

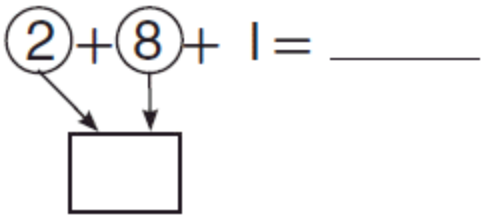

Make a ten. Add the other number to find the sum. 1.OA.3

_____

_____

Select the correct answer.

__ 5.

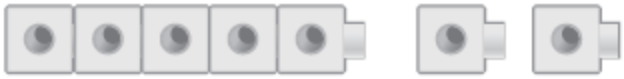

Count back to subtract. Start with 7. 1.OA.5

7 – 2 = _____

a. 2 b. 3
c. 4 d. 5

__ 6.

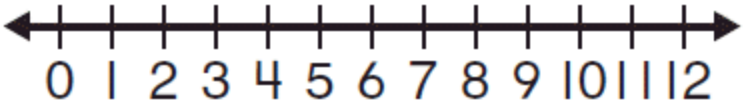

Use the number line to subtract. What is the difference? 1.OA.5

10 – 2 = _____

a. 5 b. 6
c. 7 d. 8

Name:_____ Class:_____ Date:_____

GR1 Q2 Benchmark Teacher Copy

Write the correct answer.

7. Use related facts to add and subtract. 1.OA.4

7 + 6 = _____

13 – 7 = _____

_____

_____

8. Write a subtraction number sentence. Then write a related addition sentence. Sara had 6 fruit bars. She gave 4 to friends. How many fruit bars does Sara have now? 1.OA.4

_____ – _____ = _____

_____ + _____ = _____

_____

_____

Name:_____ Class:_____ Date:_____

GR1 Q2 Benchmark Teacher Copy

Answer Key

1. d

2. d

3. 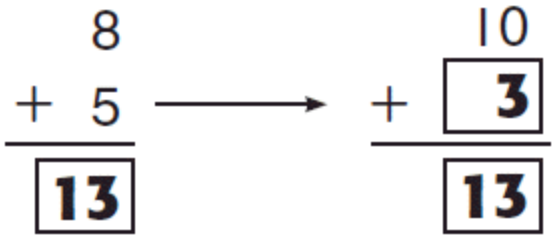

4. 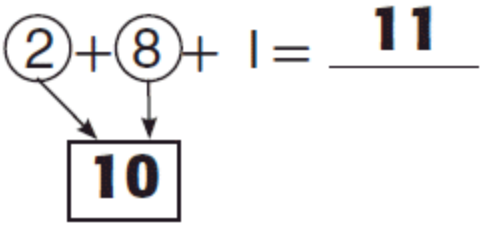

5. d

6. d

7. 13; 6

8. $6 - 4 = 2$;
$4 + 2 = 6$ or $2 + 4 = 6$