Name:_____ Class:_____ Date:_____

GR1 Q4 Pre Test Benchmark Student Copy

Indicate the answer choice that best completes the statement or answers the question.

1. Which is the shortest crayon? 1.MD.1

a.
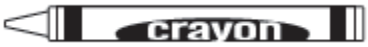

b.
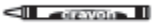

c.
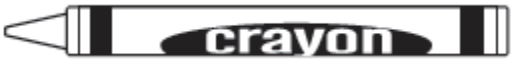

d.
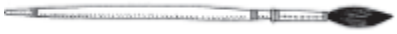

2.

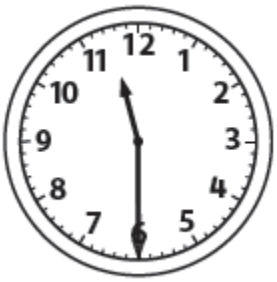

Choose the time. 1.MD.3

a. half past 10 b. 11 o'clock
c. half past 11 d. half past 12

Name:_____ Class:_____ Date:_____

GR1 Q4 Pre Test Benchmark Student Copy

3.

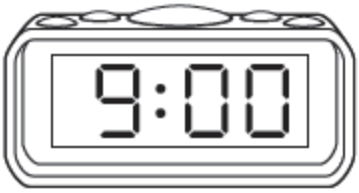

Choose the time. 1.MD.3

a. half past 8 b. 9 o'clock
c. half past 9 d. 10 o'clock

4. Is the 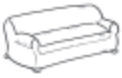 longer than or shorter than the 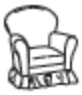 ? 1.MD.1

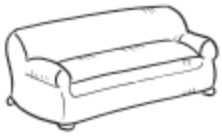

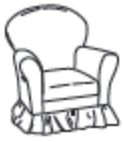

_____

Name:_____ Class:_____ Date:_____

GR1 Q4 Pre Test Benchmark Student Copy

Write the time. 1.MD.3

5.

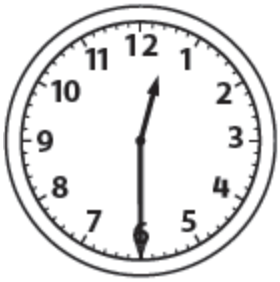

half past _____

6.

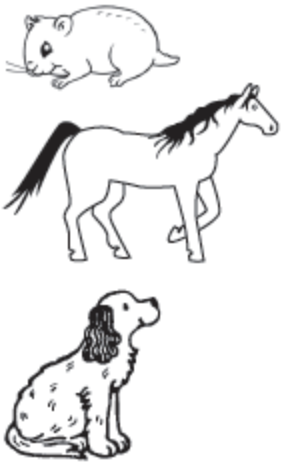

Write 1 for long, 2 for longer, 3 for longest 1.MD.1

_____

_____

_____

Name:_____ Class:_____ Date:_____

GR1 Q4 Pre Test Benchmark Student Copy

Write the time. 1.MD.3

7.

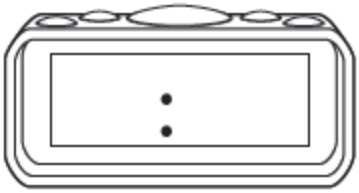

half past 6

8.

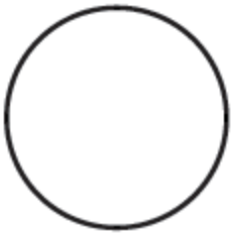

Draw lines to show 4 equal parts. 1.G.3

9.

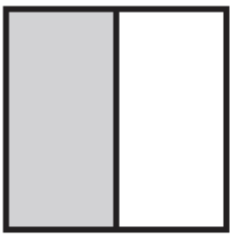

Write how many parts are shaded. 1.G.3

_____ of _____ parts