Name:_____ Class:_____ Date:_____

Gr1 Q4 Post Test Benchmark Student Copy

Write the time. 1.MD.3

1.

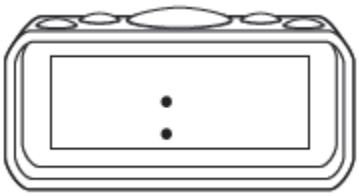

half past 6

2.

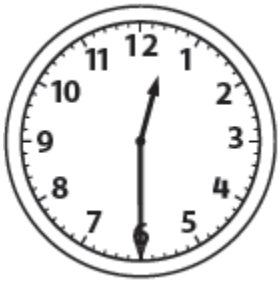

half past _____

Name:_____ Class:_____ Date:_____

Gr1 Q4 Post Test Benchmark Student Copy

Indicate the answer choice that best completes the statement or answers the question.

3. Which is the shortest crayon? 1.MD.1

a.

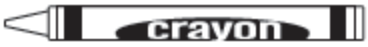

b.

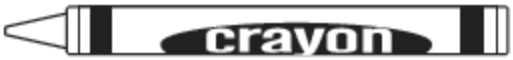

c.

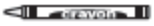

d.

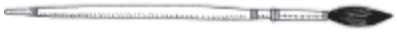

4.

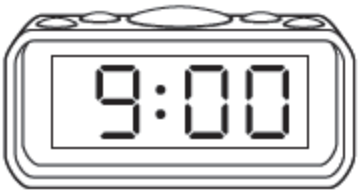

Choose the time. 1.MD.3

a. half past 8 b. half past 9

c. 10 o'clock d. 9 o'clock

5.

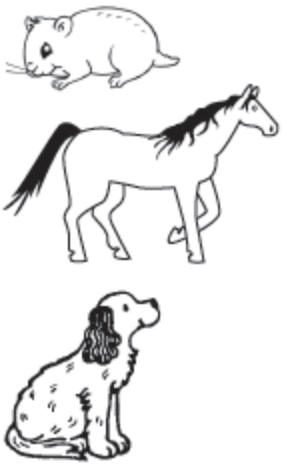

Write 1 for long, 2 for longer, 3 for longest 1.MD.1

_____

_____

_____

6.

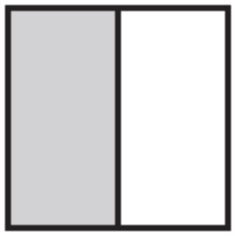

Write how many parts are shaded. 1.G.3

_____ of _____ parts

7.

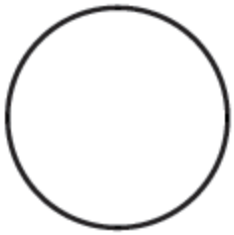

Draw lines to show 4 equal parts. 1.G.3

8. Is the 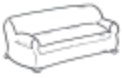 longer than or shorter than the 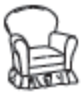 ? 1.MD.1

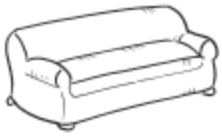

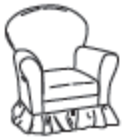

_____

Name:_____ Class:_____ Date:_____

Gr1 Q4 Post Test Benchmark Student Copy

Indicate the answer choice that best completes the statement or answers the question.

9.

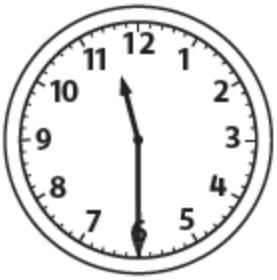

Choose the time**.** 1.MD.3

a. half past 10 b. half past 11
c. half past 12 d. 11 o'clock