Name:_____ Class:_____ Date:_____

GR2 Q4 Pre Test Benchmark Teacher Copy

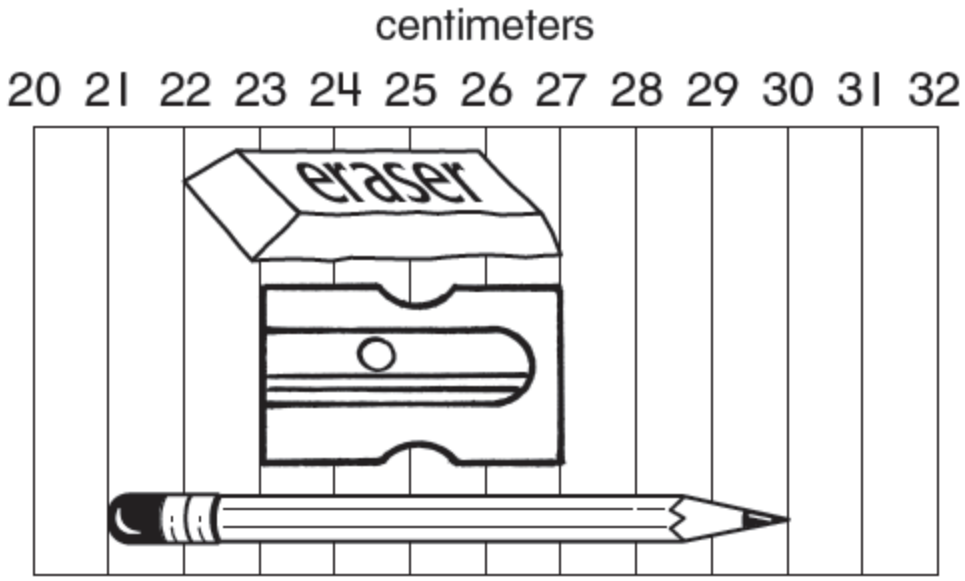

Use the number line below.

1. How much longer is the pencil than the pencil sharpener? 2.MD.4

_____ centimeters

___ 2. Arthur drew a green line that is 14 inches long. He drew a yellow line that is 5 inches long. How long are both lines in all? 2.MD.5

a. 9 inches b. 19 inches
c. 10 inches d. 20 inches

Solve.

3. Katie's blue scarf is 55 centimeters long. Her red scarf is 80 centimeters long. How much longer is the red scarf?
2.MD.4
_____ centimeters

Name:_____ Class:_____ Date:_____

GR2 Q4 Pre Test Benchmark Teacher Copy

4. Which object is about 3 centimeters long, a glue stick, a marker, or a paper clip? 2.MD.3

_____

What time did the activity take place? 2.MD.7

___ 5.

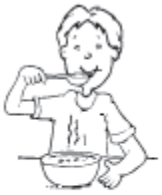

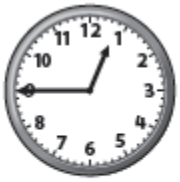

We ate lunch.

a. 9:00 A.M. b. 9:00 P.M.

c. 12:45 A.M. d. 12:45 P.M.

Read the time. Then write the time. 2.MD.7

6.

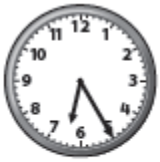

_____:_____ _____

Name:_____ Class:_____ Date:_____

GR2 Q4 Pre Test Benchmark Teacher Copy

Read the time. Then draw the clock and the minute hand to show the time.

7. 2.MD.7

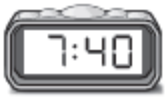

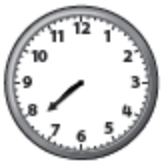

What time is shown on each clock?

___ 8.

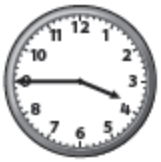

2.MD.7

a. quarter past 3 b. quarter til 3

c. quarter til 4 d. quarter past 4

___ 9. Carson is at home. He is going swimming at 2:45. He has 4 hours to wait. What time is it now? 2.MD.7

a. quarter til 11 b. quarter past 11

c. quarter til 12 d. quarter past 12

Name:_____ Class:_____ Date:_____

GR2 Q4 Pre Test Benchmark Teacher Copy

Choose the letter(s) of the shape(s) that match the name.

10. parallelogram 2.G.1

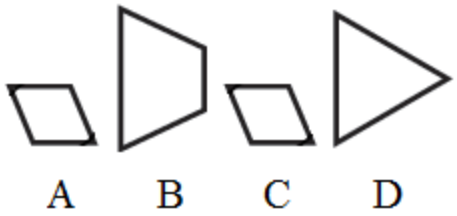

11. square 2.G.1

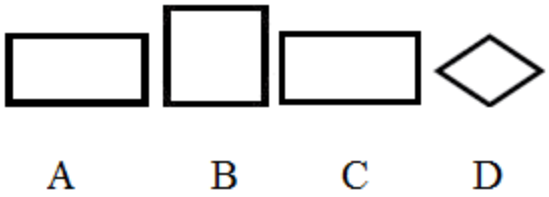

___ 12. Select the shape that has been partitioned into halves. 2.G.3

a. 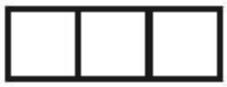

b. 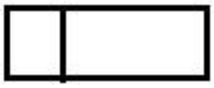

c. 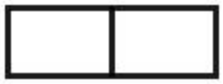

d. 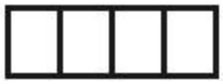

Name:_____ Class:_____ Date:_____

GR2 Q4 Pre Test Benchmark Teacher Copy

___ 13. Select the shape that has been partitioned into thirds. 2.G.3

a. 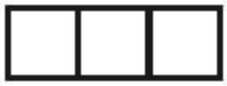

b. 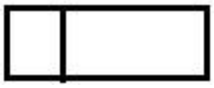

c. 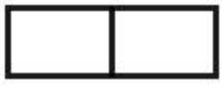

d. 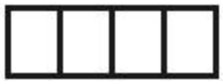

Read each question carefully.
Choose the correct answer.

___ 14. Steve is three inches taller than a yard. How many inches tall is Steve? 2.MD.5

a. 33 inches
b. 36 inches
c. 39 inches

15. Which object is about 4 inches long, a paintbrush, a crayon, or a math book? 2.MD.3

_____

Name:_____ Class:_____ Date:_____

GR2 Q4 Pre Test Benchmark Teacher Copy

Answer Key

1. 5

2. B

3. 25

4. paper clip

5. D

6. 6:25

7.

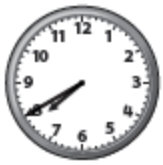

8. C

9. A

10. A; C

11. B

12. C

13. A

14. C

15. crayon