Name:_____ Class:_____ Date:_____

**GR2 Q4 Post Test Benchmark Teacher Copy**

**Read each question carefully.**
**Choose the correct answer.**

__ 1. Steve is three inches taller than a yard. How many inches tall is Steve? 2.MD.5

a. 33 inches
b. 39 inches
c. 36 inches

**Choose the letter(s) of the shape(s) that match the name.**

2.

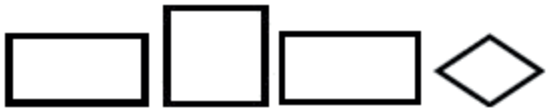

square 2.G.1

A B C D

3.

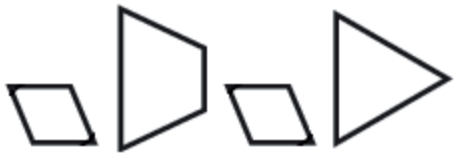

parallelogram 2.G.1

A B C D

__ 4. Carson is at home. He is going swimming at 2:45. He has 4 hours to wait. What time is it now? 2.MD.7

a. quarter past 11 b. quarter til 12
c. quarter past 12 d. quarter til 11

Name:_____ Class:_____ Date:_____

**GR2 Q4 Post Test Benchmark Teacher Copy**

## What time is shown on each clock?

___ 5. 2.MD.7

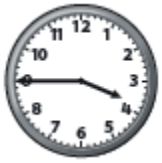

a. quarter til 3 b. quarter til 4

c. quarter past 4 d. quarter past 3

___ 6. Select the shape that has been partitioned into halves. 2.G.3

a. 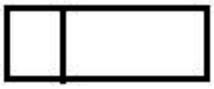

b. 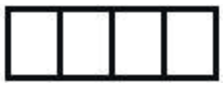

c. 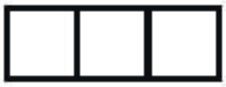

d. 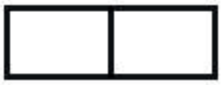

## Read the time. Then write the time. 2.MD.7

7.

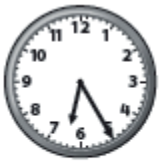

_____:_____ _____

Name:_____ Class:_____ Date:_____

**GR2 Q4 Post Test Benchmark Teacher Copy**

**Read the time. Then draw the clock and the minute hand to show the time.**

8. 2.MD.7

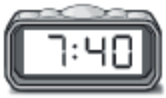


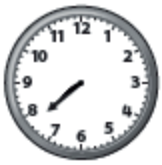

__ 9. Select the shape that has been partitioned into thirds. 2.G.3

a. 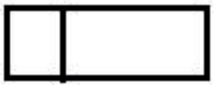

b. 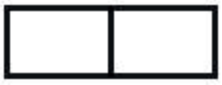

c. 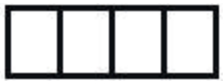

d. 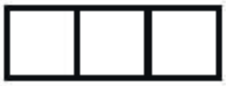

**Solve.**

10. Which object is about 3 centimeters long, a glue stick, a marker, or a paper clip? 2.MD.3 _

_____

11. Katie's blue scarf is 55 centimeters long. Her red scarf is 80 centimeters long. How much longer is the scarf? 2.MD.4

_____ centimeters

Name:_____ Class:_____ Date:_____

**GR2 Q4 Post Test Benchmark Teacher Copy**

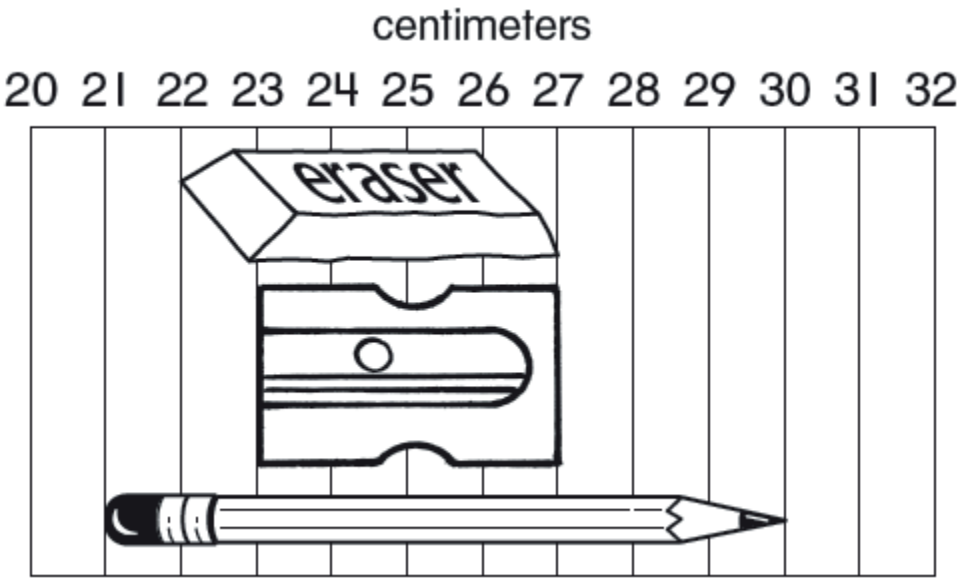

**Use the number line below.**

12. How much longer is the pencil than the pencil sharpener? 2.MD.4

_____ centimeters

**What time did the activity take place? 2.MD.7**

___ 13.

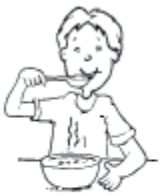

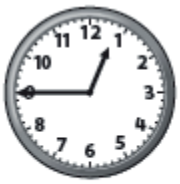

We ate lunch.

a. 12:45 A.M. b. 9:00 P.M.

c. 12:45 P.M. d. 9:00 A.M.

14. Which object is about 4 inches long, a paintbrush, a crayon, or a math book? 2.MD.3

_____

__ 15. Arthur drew a green line that is 14 inches long. He drew a yellow line that is 5 inches long. How long are both lines in all? 2.MD.5

a. 20 inches b. 9 inches
c. 10 inches d. 19 inches

Name:_____ Class:_____ Date:_____

**GR2 Q4 Post Test Benchmark Teacher Copy**

**<u>Answer Key</u>**

1. B

2. B

3. A; C

4. D

5. B

6. D

7. 6:25

8.

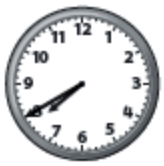


9. D

10. paper clip

11. 25

12. 5

13. C

14. crayon

15. D